Español (I) 1.4 Nombre: _____

Exercise 3 Tell the time according to each clock. The first one is done for you.

a. 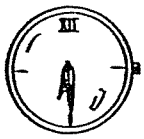 *son las seis y media*

b. 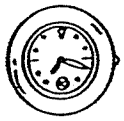 _____

c. 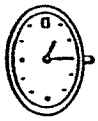 _____

d. 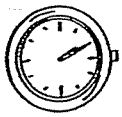 _____

e. 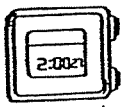 _____

f. 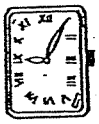 _____

g. 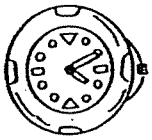 _____

h. 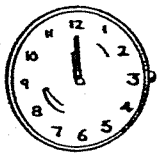 _____

i. 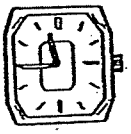 _____

j. 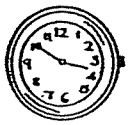 _____

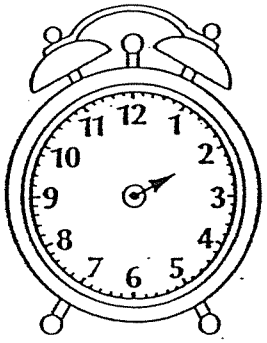

C. Here are some broken clocks. Each one has the minute hand missing. Can you put it back according to the correct time?

1.

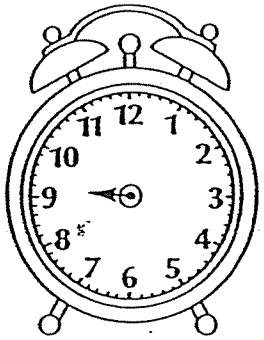

Son las dos.

4.

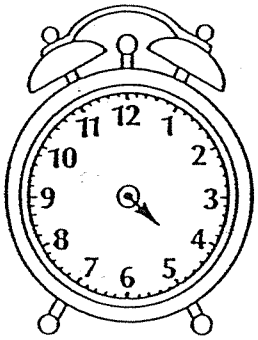

Son las nueve y once.

7.

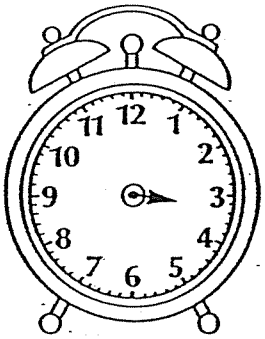

Son las cuatro y media.

2.

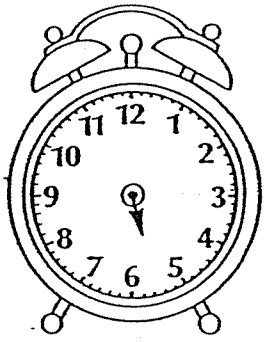

Son las tres y cuarto.

5.

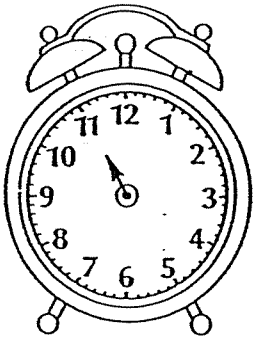

Son las seis menos veinte y cinco.

8.

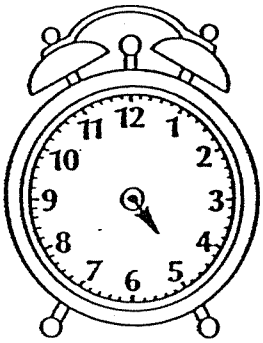

Son las once y cinco.

3.

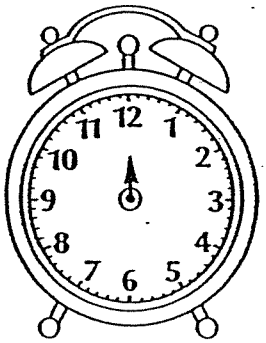

Son las cinco menos diez.

6.

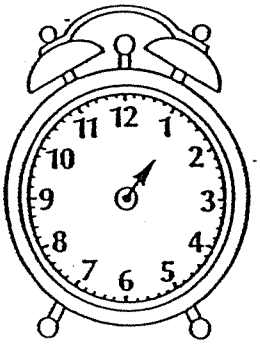

Es medianoche.

9. Es la una y cuarto.

/18